**Geometry**
**8-2 Worksheet**

Find the area of each trapezoid, rhombus or kite.

1.

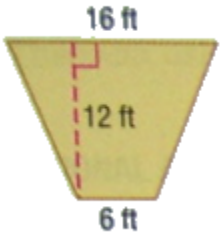


2.

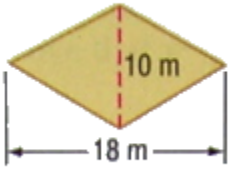


3.

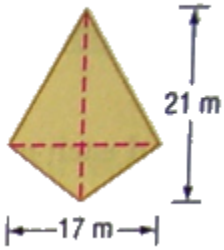


4.

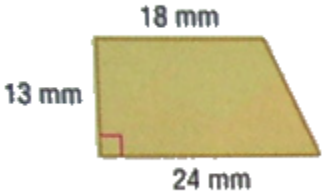


5.

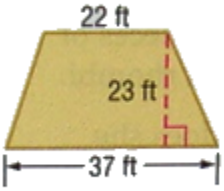


6.

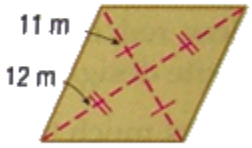

7.

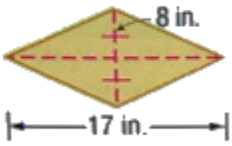


8.

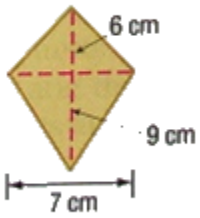


9.

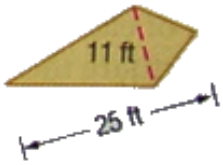


Find the value of x.

10.

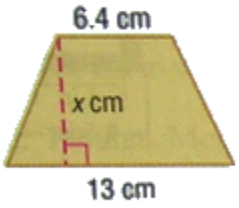

A=78 $cm^2$

11.

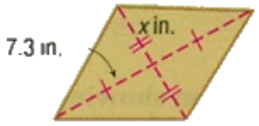

A=96 $in^2$

12.

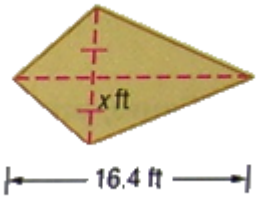

A=104 $ft^2$

13. One diagonal of a kite is twice as long as the other diagonal. If the area of the kite is 240 square inches, what are the lengths of the diagonals?

14. The area of a rhombus is 168 square centimeters. If one diagonal is three times as long as the other, what are the lengths of the diagonals?

15. A trapezoid has a height of 8 meters, a base length of 12 meters, and an area of 64 square meters. What is the length of the other base?

16. Antonio and Madeline want to draw a trapezoid that has a height of 4 units and an area of 18 square units. Antonio says that only one trapezoid will meet the criteria. Madeline disagrees and thinks that she can draw several trapezoids with a height of 4 units and an area of 18 square units. Is either of them correct? Explain your reasoning.

Name_____

# Area of Squares, Rectangles, and Parallelograms

Date_____ Period____

**Find the area of each.**

1)

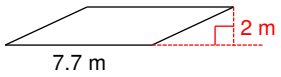


2)

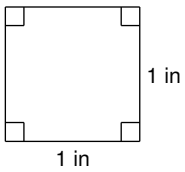


3)

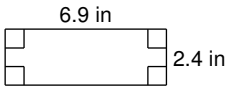


4)

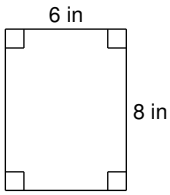


5)

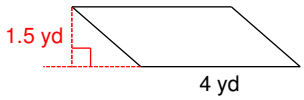


6)

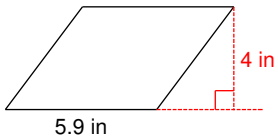


7)

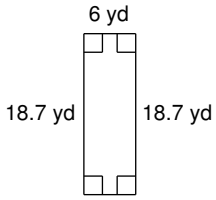


8)

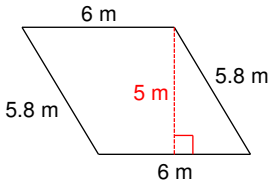

9)

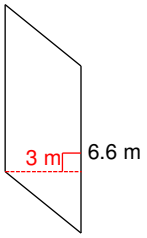


10)

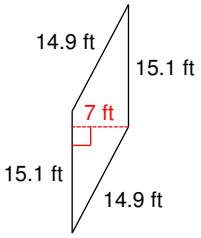


11)

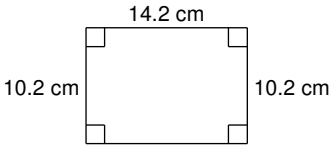


12)

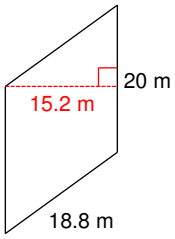


13)

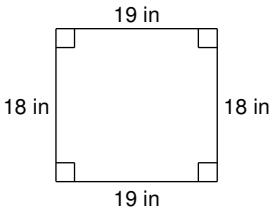


14)

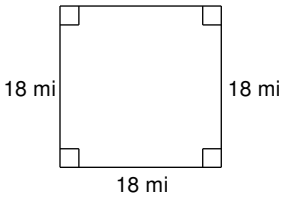

Name_____

# Area of Trapezoids

Date_____ Period____

**Find the area of each.**

1)

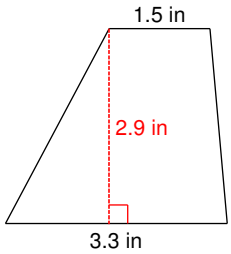


2)

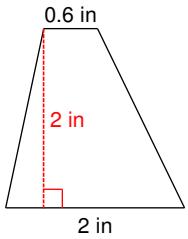


3)

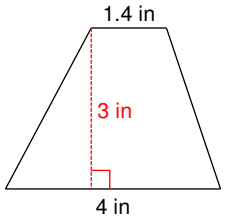


4)

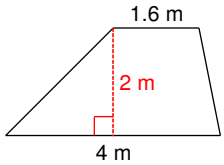


5)

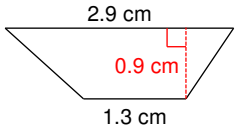


6)

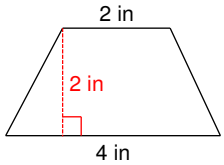

7)

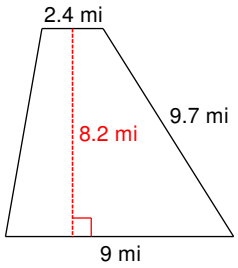


8)

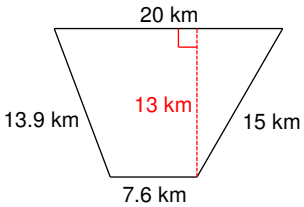


9)

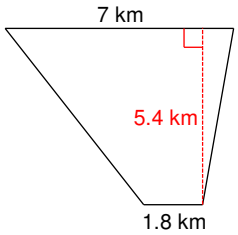


10)

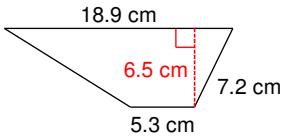


11)

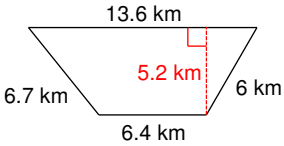


12)

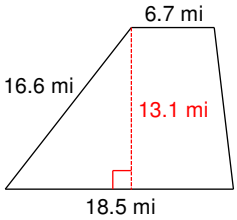


13)

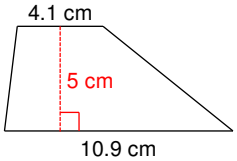


14)

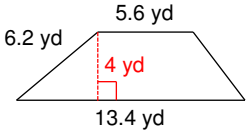

Name_____

# Area of Triangles

Date_____ Period____

**Find the area of each.**

1)

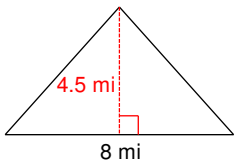


2)

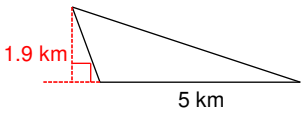


3)

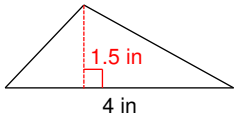


4)

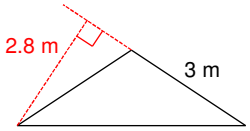


5)

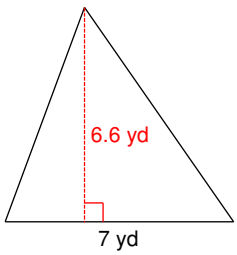


6)

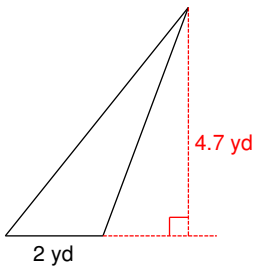

7)

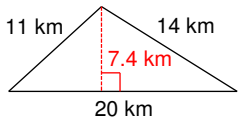


8)

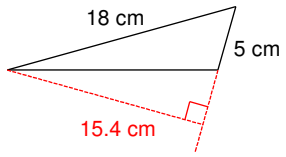


9)

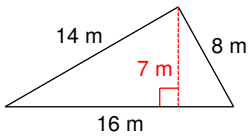


10)

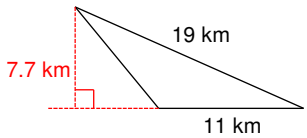


11)

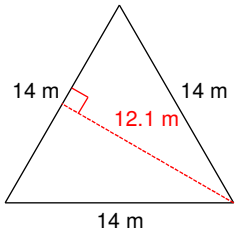


12)

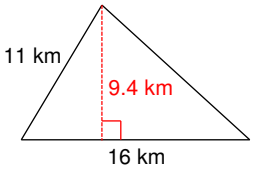


13)

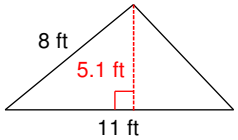


14)

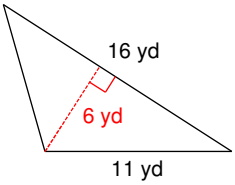

Name_____

# Circles

Date_____ Period____

**Find the circumference of each circle. Round to the nearest tenth.**

1)

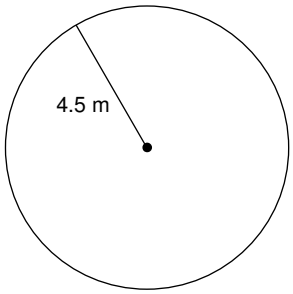


2)

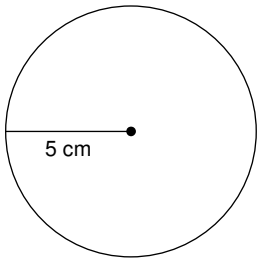


3)

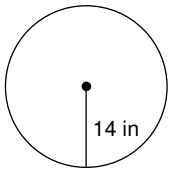


4)

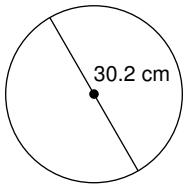


5)

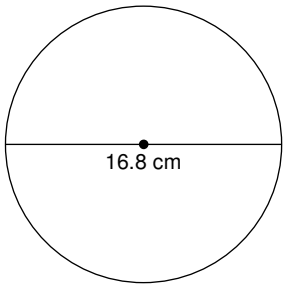


6)

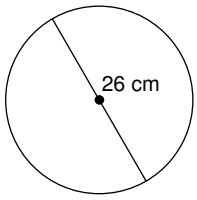


7) radius = 12 yd

8) radius = 5.5 mi

**Find the area of each. Round to the nearest tenth.**

9)

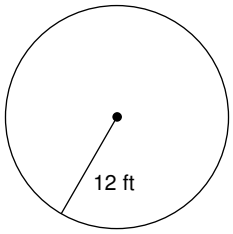


10)

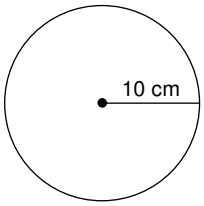


11)

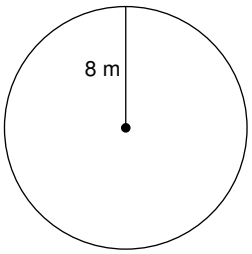


12)

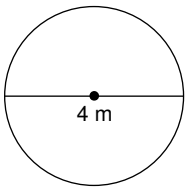


13)

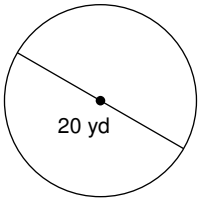


14)

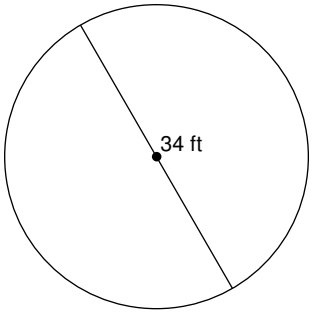


15) radius = 8 ft

16) radius = 5 cm

**Find the diameter of each circle.**

17) area = $4\pi$ in$^2$

18) area = $49\pi$ yd$^2$

19) circumference = $162\pi$ yd

20) circumference = $30\pi$ yd

Name_____

# Area of Squares, Rectangles, and Parallelograms

Date_____ Period____

**Find the area of each.**

1)

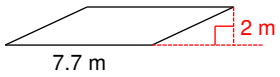


15.4 m²

2)

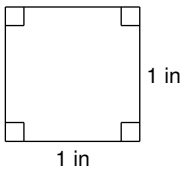


1 in²

3)

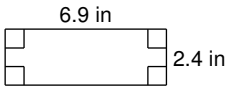


16.56 in²

4)

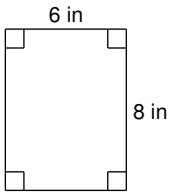


48 in²

5)

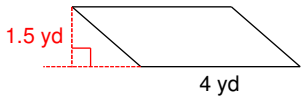


6 yd²

6)

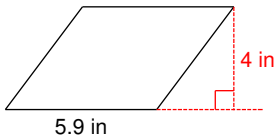


23.6 in²

7)

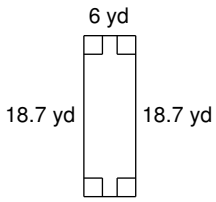


112.2 yd²

8)

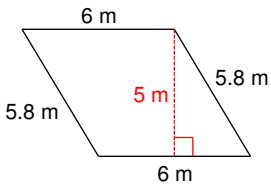


30 m²

9)

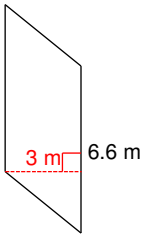


19.8 m²

10)

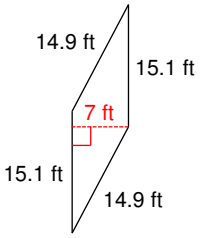


105.7 ft²

11)

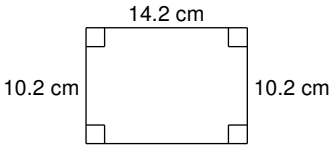


144.84 cm²

12)

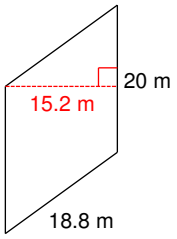


304 m²

13)

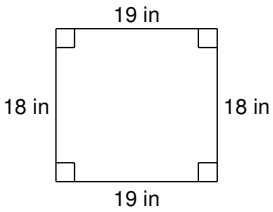


342 in²

14)

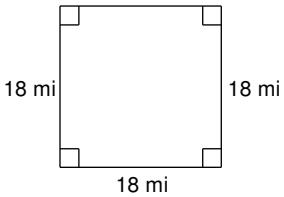


324 mi²

Create your own worksheets like this one with **Infinite Pre-Algebra**. Free trial available at KutaSoftware.com

Name_____

# Area of Trapezoids

Date_____ Period____

**Find the area of each.**

1)

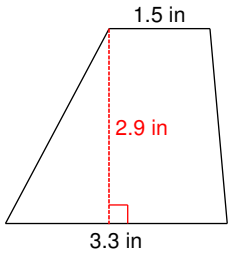


6.96 in²

2)

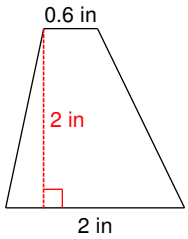


2.6 in²

3)

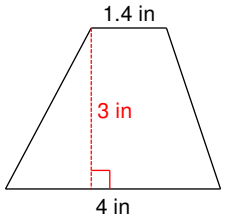


8.1 in²

4)

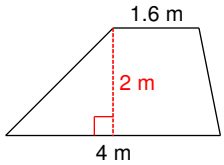


5.6 m²

5)

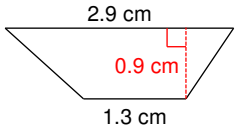


1.89 cm²

6)

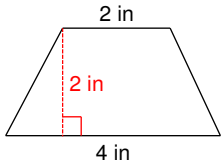


6 in²

7)

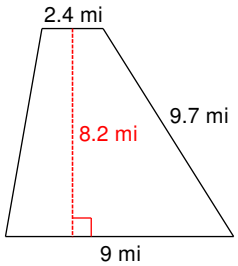


46.74 mi²

8)

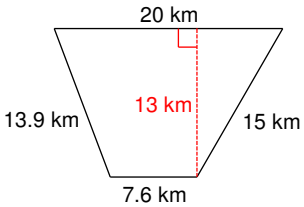


179.4 km²

9)

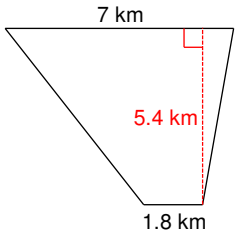


23.76 km²

10)

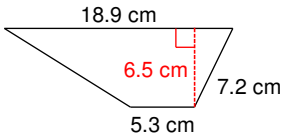


78.65 cm²

11)

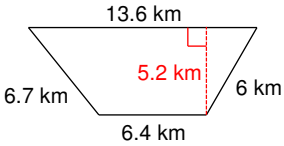


52 km²

12)

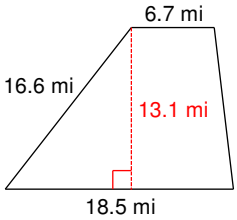


165.06 mi²

13)

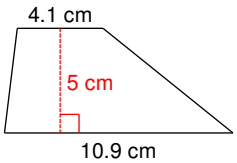


37.5 cm²

14)

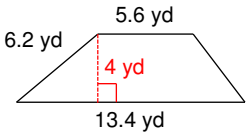


38 yd²

Create your own worksheets like this one with **Infinite Pre-Algebra**. Free trial available at KutaSoftware.com

Name_____

# Area of Triangles

Date_____ Period____

**Find the area of each.**

1)

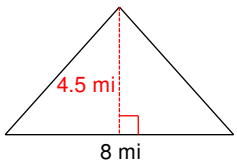


18 mi²

2)

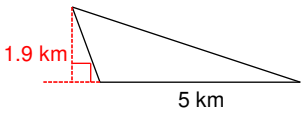


4.75 km²

3)

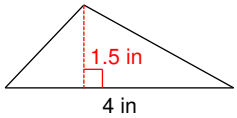


3 in²

4)

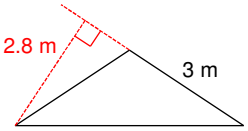


4.2 m²

5)

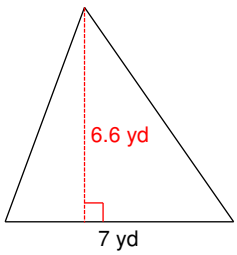


23.1 yd²

6)

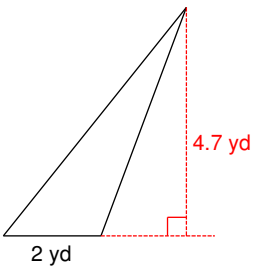


4.7 yd²

7)

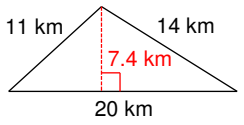


74 km²

8)

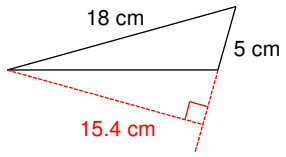


38.5 cm²

9)

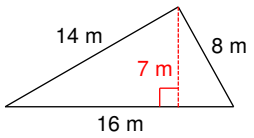


56 m²

10)

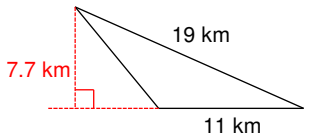


42.35 km²

11)

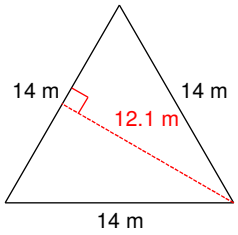


84.7 m²

12)

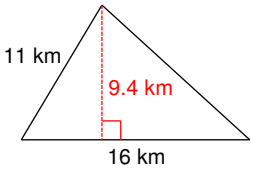


75.2 km²

13)

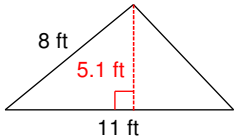


28.05 ft²

14)

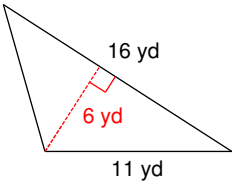


48 yd²

Create your own worksheets like this one with **Infinite Pre-Algebra**. Free trial available at KutaSoftware.com

Name_____

# Circles

Date_____ Period____

**Find the circumference of each circle. Round to the nearest tenth.**

1)

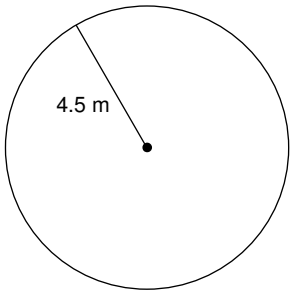


28.3 m

2)

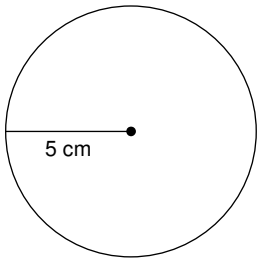


31.4 cm

3)

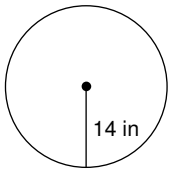


88 in

4)

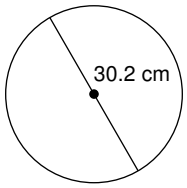


94.9 cm

5)

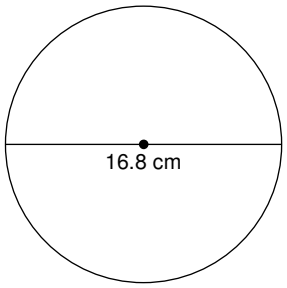


52.8 cm

6)

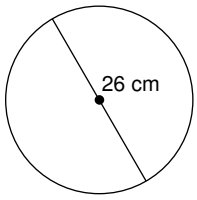


81.7 cm

7) radius = 12 yd

75.4 yd

8) radius = 5.5 mi

34.6 mi

**Find the area of each. Round to the nearest tenth.**

9)

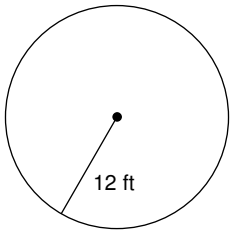


452.4 ft²

10)

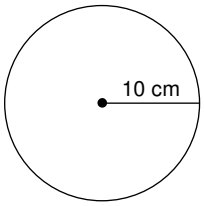


314.2 cm²

11)

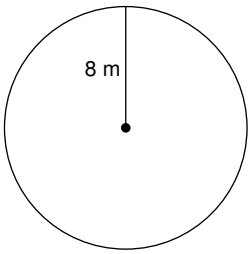


201.1 m²

12)

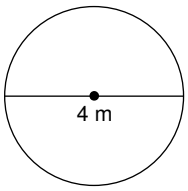


12.6 m²

13)

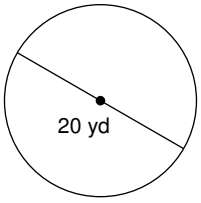


314.2 yd²

14)

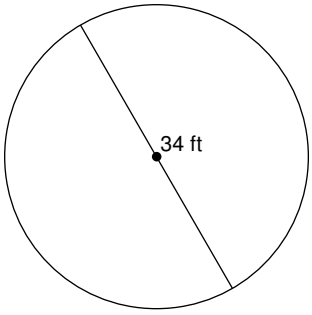


907.9 ft²

15) radius = 8 ft

201.1 ft²

16) radius = 5 cm

78.5 cm²

**Find the diameter of each circle.**

17) area = $4\pi$ in²

4 in

18) area = $49\pi$ yd²

14 yd

19) circumference = $162\pi$ yd

162 yd

20) circumference = $30\pi$ yd

30 yd

Create your own worksheets like this one with **Infinite Pre-Algebra**. Free trial available at KutaSoftware.com